Chapter 3: Analysis of bivariate data

1. Tabular and graphical methods:
   - Absolute and relative frequency tables
   - Marginal and conditional frequencies
   - Graphical representations

2. Numerical summary:
   - Covariance
   - Correlation coefficient
   - Regression line

3. How data change over time:
   - Time series
   - Characteristics of time series: trend, seasonal and stationary components
   - Index numbers

Motivation

In chapter 2, we studied the characteristics of a single variable. However, in many situations we measure two or more variables at the same time

Number of languages spoken and Province of birth
Population and Parliamentary seats in a community

As well as analyzing the variables individually, we wish to see whether there is any relation between them.

Data (x_1,y_1), (x_2,y_2), …, (x_N,y_N)

3.1: Tabular and graphical methods

X = Number of languages spoken(1,2,3)
Y = Province of birth (Cataluña, Galicia, Pais Vasco, Other)

Results of 40 people:

(1,O) (2,C) (2,G) (1,G) (2,P) (2,C) (1,O) (2,O) (2,C) (3,P)
(2,C) (2,G) (1,G) (1,O) (2,O) (1,P) (2,C) (2,P) (2,O) (2,P)
(3,C) (2,G) (1,O) (1,O) (2,O) (2,C) (2,P) (3,C) (2,G) (2,P)
(1,O) (1,G) (1,O) (2,C) (3,C) (2,P) (2,G) (1,G) (2,C) (1,O)

The two-way table

X / Y	C	G	P	O	
1	0	4	1	8	
2	8	5	6	4	
3	3	0	1	0	
					40

There are 40 people in the sample

There are 3 Catalans who speak 3 languages.

The table with relative frequencies

X / Y	C	G	P	O	
1	0	0,1	0,025	0,2	
2	0,2	0,125	0,15	0,1	
3	0,075	0	0,025	0	
					1

What if we aren't interested in the provinces?

Marginal frequencies

X / Y	C	G	P	O	Total
1	0	4	1	8	13
2	8	5	6	4	23
3	3	0	1	0	4
Total	11	9	8	12	40

What is the mean number of languages spoken?

What if we are only interested in the languages spoken by Gallegos?

X / Y	C	G	P	O	Total
1	0	0,1	0,025	0,2	0,325
2	0,2	0,125	0,15	0,1	0,575
3	0,075	0	0,025	0	0,1
Total	0,275	0,225	0,2	0,3	1

Conditional frequencies

X given Y=G	Frequency	Rel. Frec.
1	4	0,44444444
2	5	0,55555556
3	0	0
Total	9	1

= 0,125 / 0,225 is the proportion of Gallegos who speak two languages

¿What is the mean number of languages spoken by Gallegos?

Is there any difference from the previous result?

Look out!

Many (the majority) of the tables presented in the press are tables of conditional frequencies.

Pregunta 1

En los últimos seis meses, ¿ha adquirido Ud. o algún miembro de su hogar alguno de los siguientes bienes?

	TOTAL	RECUERDO DE VOTO EN ELECCIONES GENERALES DE 2011													
		PP	PSOE	IU	UPyD	CiU	Otros	No tenía edad	En blanco	Voto nulo	No votó	No recuerda	N.C.	No tiene la nacionalidad	No especifica la nacionalidad
Automóvil/moto															
Sí, él/ella ha adquirido	3,4	3,1	3,9	4,8	0,0	0,0	6,6	3,7	3,8	11,1	4,0	1,4	2,4	4,7	0,0
Sí, lo ha adquirido otra persona de su hogar	2,6	4,6	2,5	1,6	0,0	5,3	4,9	5,6	3,8	11,1	0,9	0,0	1,7	1,6	0,0
No	94,0	92,3	93,6	93,7	100,0	94,7	88,5	90,7	92,3	77,8	95,2	98,6	95,9	93,8	100,0
N.S	0,0	0,0	0,0	0,0	0,0	0,0	0,0	0,0	0,0	0,0	0,0	0,0	0,0	0,0	0,0
N.C	0,0	0,0	0,0	0,0	0,0	0,0	0,0	0,0	0,0	0,0	0,0	0,0	0,0	0,0	0,0
(N)	(1404)	(260)	(204)	(63)	(24)	(19)	(61)	(54)	(52)	(9)	(227)	(69)	(296)	(64)	(2)

TOTAL RECUERDO DE VOTO EN ELECCIONES GENERALES DE 2011

How many people have bought a car?
How many PSOE voters have bought a car?

CIS September 2013

Exercise (Test question)

A statistical institute has carried out a survey to predict the voting habits of first time voters, currently of ages 18 to 20 in the next elections in the UK. The number of people sampled was 3000. It is wished to study the relationship between the intention to vote and age. Let X = Political party and Y = age of the respondent:

	18	19	20
Conservative	450	300	210
Labour	250	270	330
Liberal	145	170	200
Nationalist groups	95	150	180
Independents	50	115	85

Which one of the following options is correct?

a) 33.5% of the people sampled are under 20 years old.
b) 5.67% of the people sampled are 19 year old Liberal voters.
c) 10% of the people sampled are Independents.
d) 10% of 19 year olds are Conservative voters.

Exercise (Test question)

Following from the previous question, signal the correct answer.

a) 31.76% of the people who intend to vote Labour are 20 years old.
b) 29.41% of the prospective Labour voters are 19 years old.
c) 29.41% of the prospective Labour voters are 18 years old.
d) 38.82% of the people who intend to vote Labour are 19 years old.

	18	19	20
Conservative	450	300	210
Labour	250	270	330
Liberal	145	170	200
Nationalist groups	95	150	180
Independents	50	115	85

Exercise (Test question)

The following data are the number of votes emitted by undergraduate students in the different campuses of the UC3M in favour of each of the rectoral candidates in the previous elections:

	Luciano Parejo	Francisco Marcellán	Daniel Peña
Getafe	954	525	330
Leganes	130	534	187
Colmenarejo	665	21	14

Which one of the following options is correct?

a) Over 50% of the students who voted were in favour of Luciano Parejo as rector.
b) More than 20% of the student voters were in favour of Daniel Peña as rector.
c) Over 1/3 of the student voters were in favour of Paco Marcellán as rector.
d) Fewer than half of the student voters were based in Getafe.

Exercise (Test question)

Following from the previous question, signal the correct answer.

	Luciano Parejo	Francisco Marcellán	Daniel Peña
Getafe	954	525	330
Leganes	130	534	187
Colmenarejo	665	21	14

a) Approximately 54.55% of the students in Getafe are in favour of Luciano Parejo.
b) Approximately 54.55% of the students who voted for Luciano Parejo come from Getafe.
c) Approximately 52.74% of the students who voted for Luciano Parejo come from Getafe.
d) None of the above.

Exercise (Exam question)

The following table presents the results (percentages) of a question about the use of the Internet to obtain information about politics and society classified according to the sex of the people sampled.

	TOTAL	SEXO	
		HOMBRE	MUJER
Usa internet para obtener información acerca de la política o la sociedad			
Todos los días	13,8	17,0	10,8
3-4 días por semana	7,5	7,4	7,5
1-2 días por semana	5,7	5,5	6,0
Con menor frecuencia	5,6	5,7	5,6
Nunca	66,3	63,3	68,9
N.S.	0,7	0,7	0,7
N.C.	0,5	0,5	0,5
(N)	(2479)	(1219)	(1260)

Which of the following is correct?

(a) Approximately 807 of the men in the sample never use the Internet to find information on politics and society.

(b) 27,8% of the people in the sample use the Internet to find information on politics and society every day.

(c) Approximately 63 of the sampled women did not reply (N.C.) to this question.

(d) None of the previous answers.

Graphical summaries

Multiple boxplots

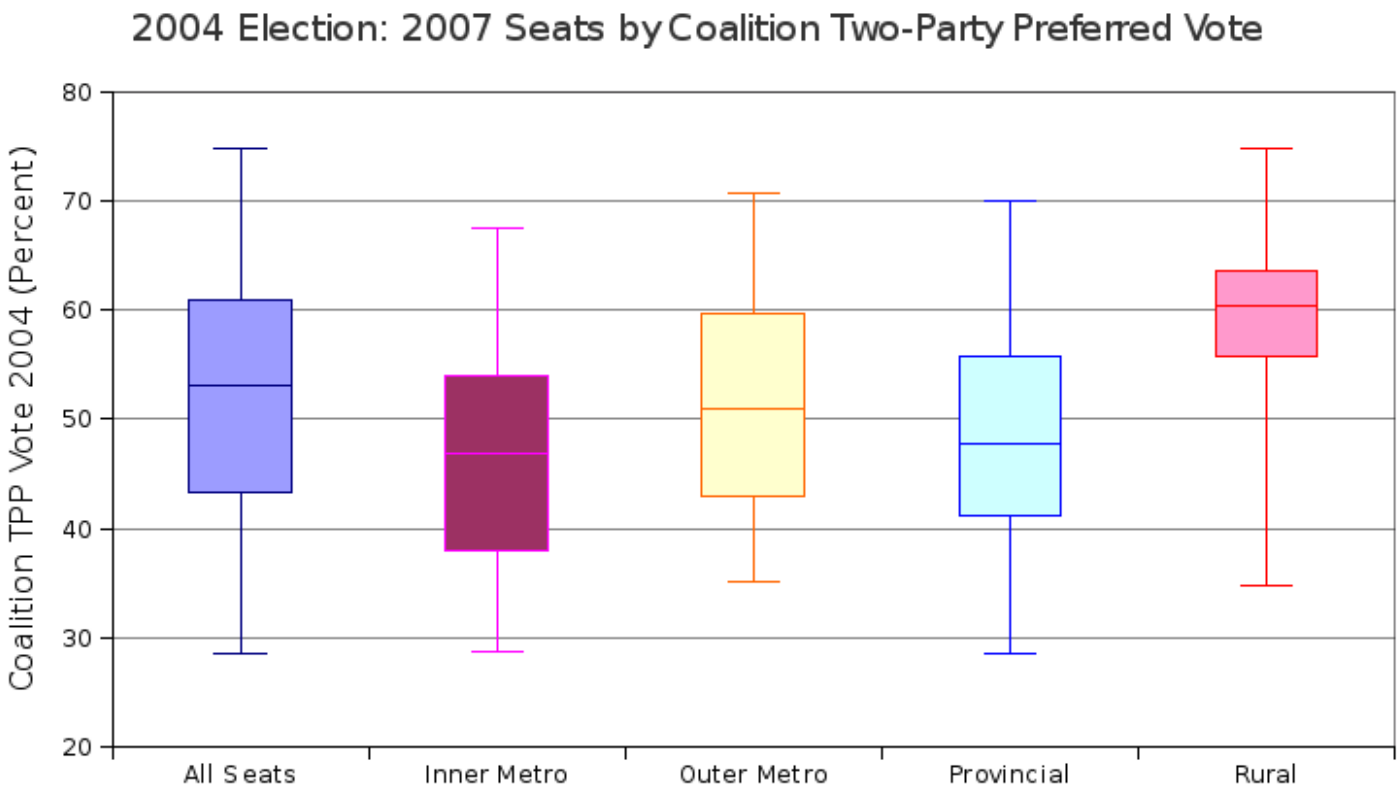

are used with a qualitative and a quantitative variable

3 dimensional histograms

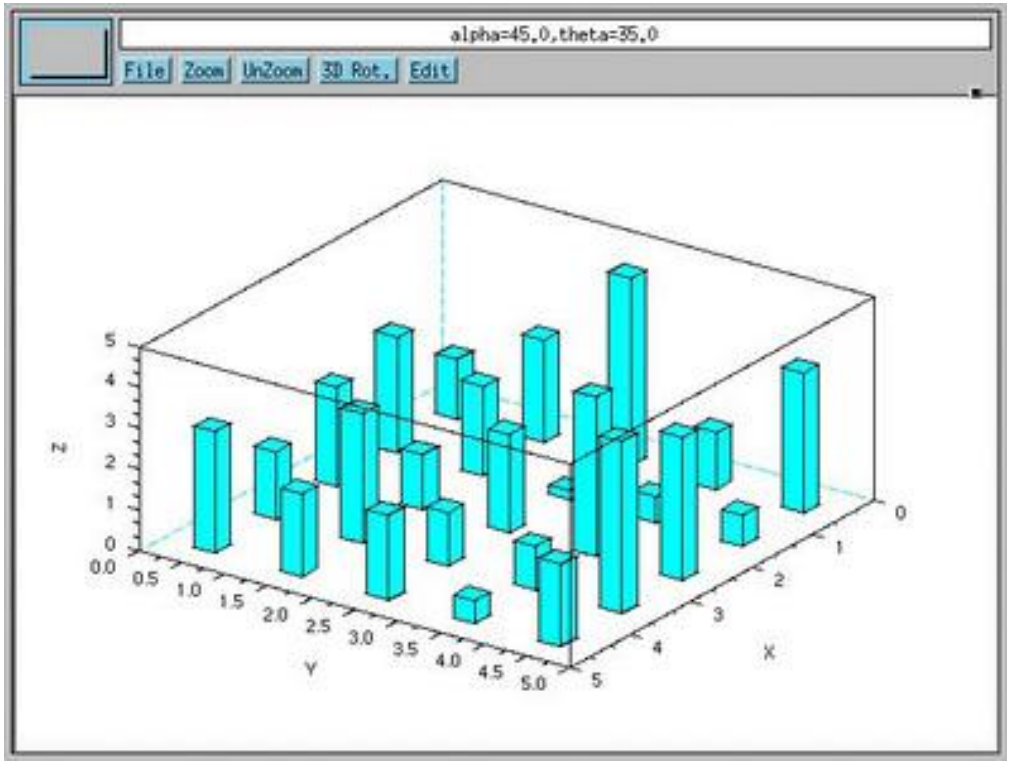

Used with two continuous variables.

Scatterplots

Is there a relation between number of seats and population?

Comunidad	Población *(enero 2006)*	% población española *(enero 2006)*	Escaños en el Congreso	% de escaños en el Congreso
Andalucía	7.975.672	17,84%	61	17,43%
Cataluña	7.134.697	15,96%	47	13,43%
Madrid	6.008.183	13,44%	35	10%
Valencia	4.806.908	10,75%	32	9,14%
Galicia	2.767.524	6,19%	24	6,86%
Castilla y León	2.523.020	5,64%	33	9,43%
País Vasco	2.133.684	4,77%	19	5,43%
Canarias	1.995.833	4,46%	15	4,28%
Castilla-La Mancha	1.932.261	4,32%	20	5,71%
Murcia	1.370.306	3,06%	9	2,57%
Aragón	1.277.471	2,86%	13	3,71%
Extremadura	1.086.373	2,43%	10	2,85%
Asturias	1.076.896	2,41%	8	2,29%
Baleares	1.001.062	2,24%	8	2,29%
Navarra	601.874	1,35%	5	1,43%
Cantabria	568.091	1,27%	5	1,43%
La Rioja	306.377	0,69%	4	1,14%
Ceuta	75.861	0,17%	1	0,29%
Melilla	66.871	0,15%	1	0,29%

Comunidades cuya representación parlamentaria es **inferior** al porcentaje de población dentro de la sociedad española.
Comunidades cuya representación parlamentaria es **superior** al porcentaje de población dentro de la sociedad española.

The scatterplot

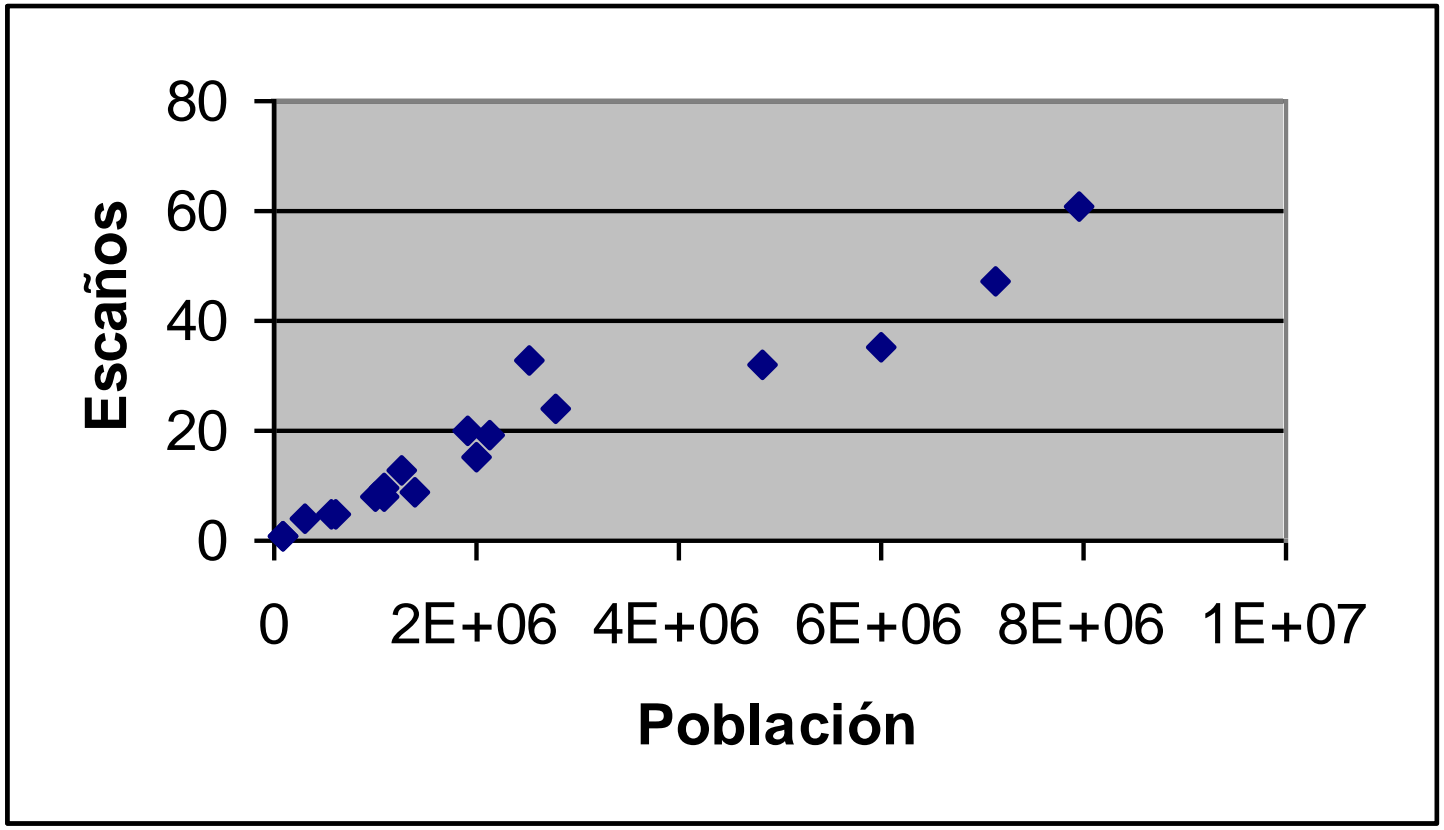

There is an approximately linear relation. How can we measure it?

3.2 Numerical summary

- The covariance measures the strength of a linear relationship between two variables
- The sample covariance is calculated using:

$$s_{xy} = \frac{1}{N}\sum_{i=1}^{N}(x_i - \bar{x})(y_i - \bar{y})$$

  – High covariance does not imply a causal relation

An alternative formula for the covariance

$$s_{xy} = \frac{1}{N}\sum_{i=1}^{N} x_i y_i - \bar{x}\bar{y}$$

This is easier if we have to calculate the covariance by hand.

Interpretation of the covariance

Cov(x,y) > 0:	X and Y tend to move in the same direction
Cov(x,y) < 0:	X and Y tend to move in opposite directions.
Cov(x,y) = 0:	There is no linear relation between X and Y.

Disadvantage of the covariance

In our example, the covariance is about 36043027,5. Does this show a strong relationship or not?

What are the units of the covariance?

How can we correct the problem?

The correlation

$$r_{xy} = \frac{s_{xy}}{s_x s_y}$$

-1<= r <= 1

r = 1: there is a perfect, positive linear relationship
r = -1: there is a perfect, negative linear relationship
r = 0: no linear relationship; data are uncorrelated

In our example, r=0,967: indicating a strong, positive relationship

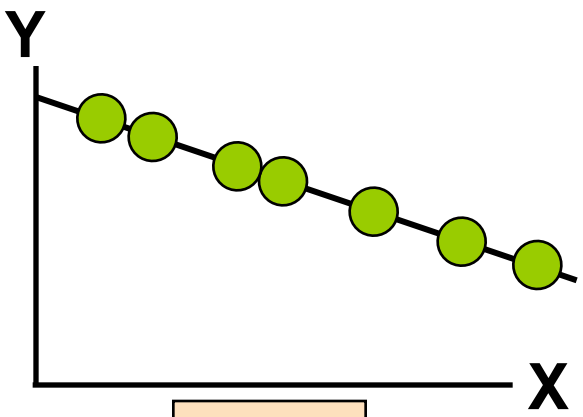

r = -1

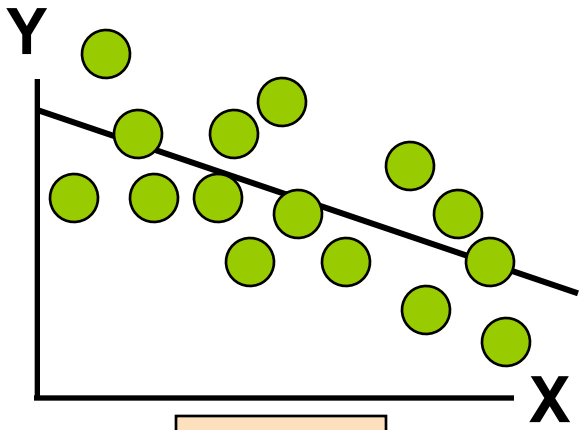

r = -.6

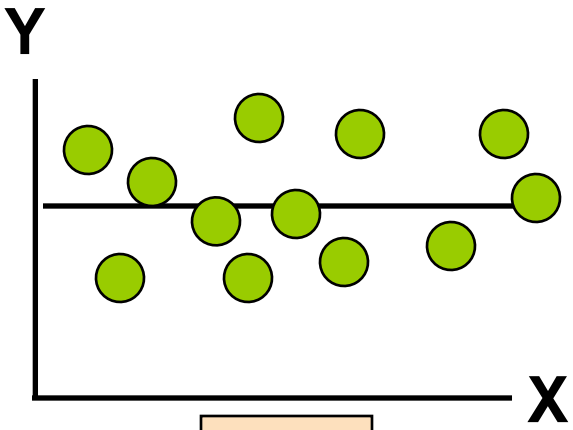

r = 0

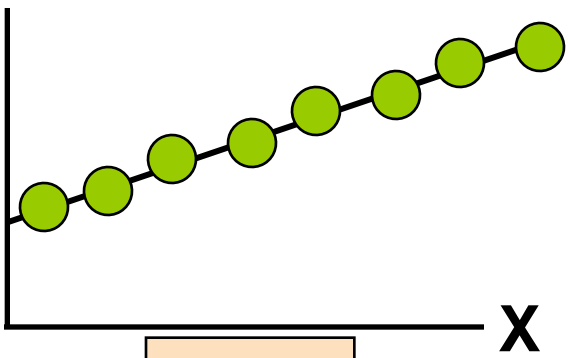

r = +1

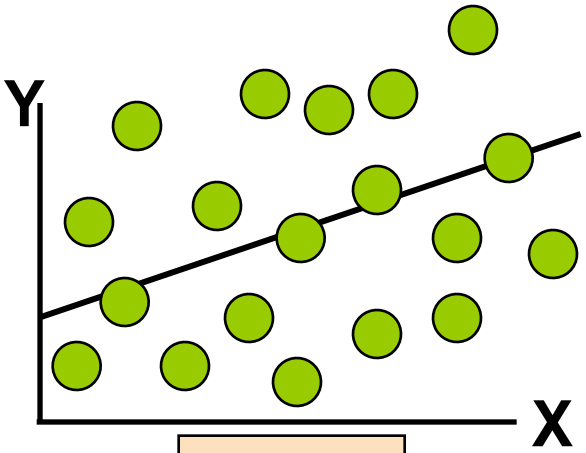

r = +.3

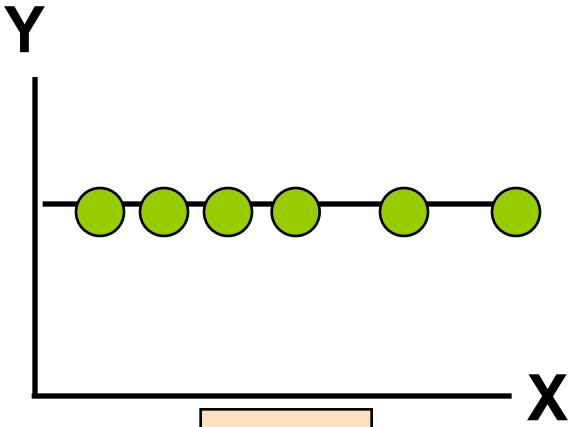

r = 0

Calculation of the covariance and correlation from a joint frequency table

The following data are the results of a survey of Politics students about the Statistics course.

		Amount of work done					
		1	2	3	4	5	Total
Satisfaction with the lecturer	1	2	2	0	1	2	7
	2	5	3	1	2	3	14
	3	2	2	8	1	3	16
	4	1	2	4	6	2	15
	5	0	1	4	7	8	20
	Total	10	10	17	17	18	72

Calculate the table of relative frequencies …

		Work done					
		1	2	3	4	5	Total
Satisfaction	1	0,028	0,028	0,000	0,014	0,028	0,097
	2	0,069	0,042	0,014	0,028	0,042	0,194
	3	0,028	0,028	0,111	0,014	0,042	0,222
	4	0,014	0,028	0,056	0,083	0,028	0,208
	5	0,000	0,014	0,056	0,097	0,111	0,278
	Total	0,139	0,139	0,236	0,236	0,250	1,000

… and the marginal means

1	2	3	4	5	
0,139	0,139	0,236	0,236	0,250	
0,139	0,278	0,708	0,944	1,250	3,319

1	0,097	0,097
2	0,194	0,389
3	0,222	0,667
4	0,208	0,833
5	0,278	1,389
		3,375

Now calculate the sum of the relative frequency x satisfaction x work.

		Amount of work done				
		1	2	3	4	5	
Satisfaction	1	0,028	0,056	0,000	0,056	0,139	
	2	0,139	0,167	0,083	0,222	0,417	
	3	0,083	0,167	1,000	0,167	0,625	
	4	0,056	0,222	0,667	1,333	0,556	
	5	0,000	0,139	0,833	1,944	2,778	
							11,880

Then the covariance is 11,880 – 3,319 x 3,375 = 0,672

There is a positive relationship between the two variables.

To calculate the correlation, first calculate the variances ...

1	2	3	4	5	
0,139	0,139	0,236	0,236	0,250	
0,139	0,556	2,125	3,778	6,250	12,85

The variance is $12,85 - 3,319^2 = 1,829$

1	0,097	0,097
2	0,194	0,778
3	0,222	2,000
4	0,208	3,333
5	0,278	6,944
		13,153

The variance is $13,153 - 3,375^2 = 1,762$

Finally, divide the covariance by the product of the square roots of the variances to calculate the correlation.

The result is 0,374.

There is a slight positive relationship between the two variables.